Salmon

A Student Journal

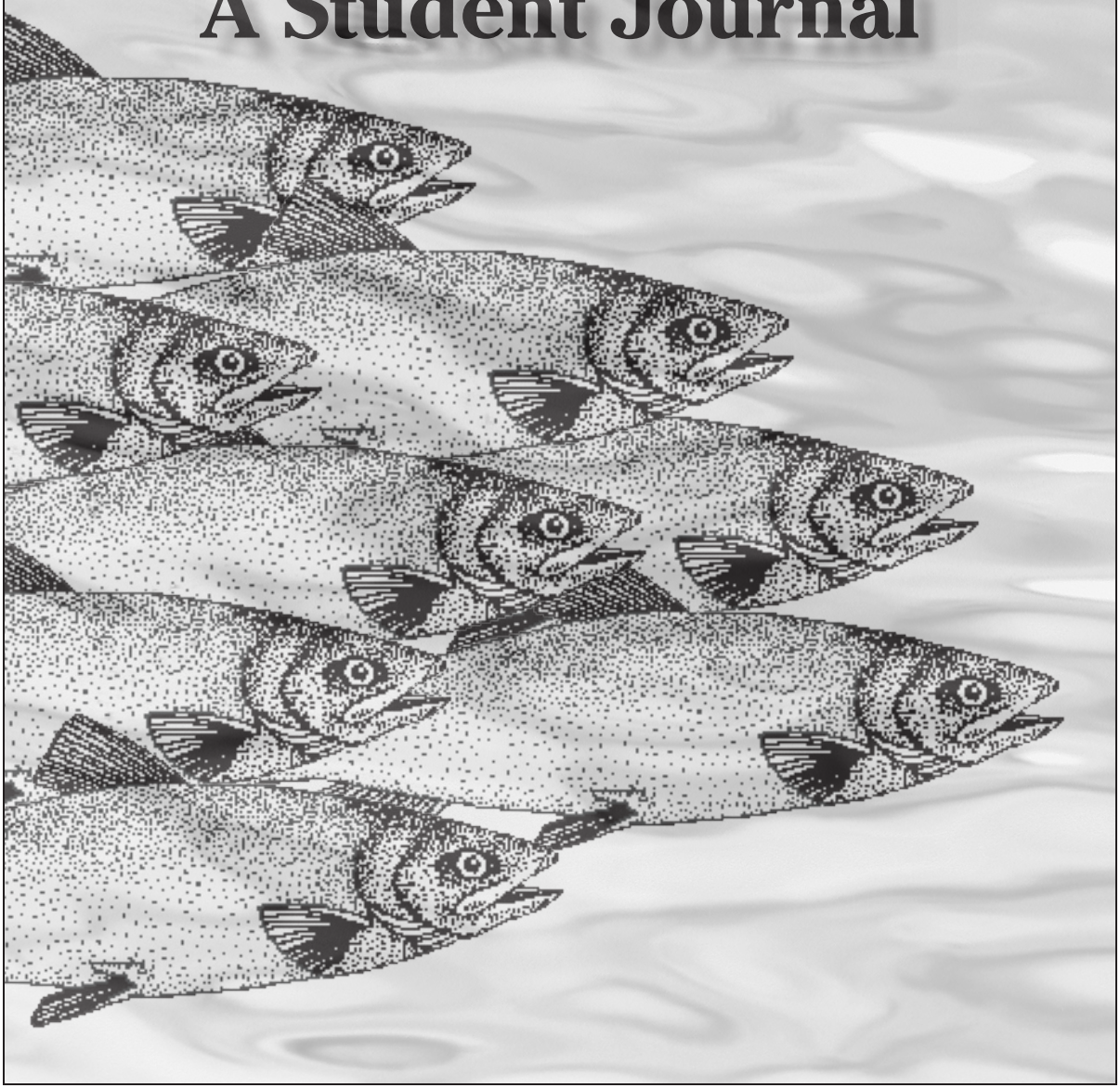

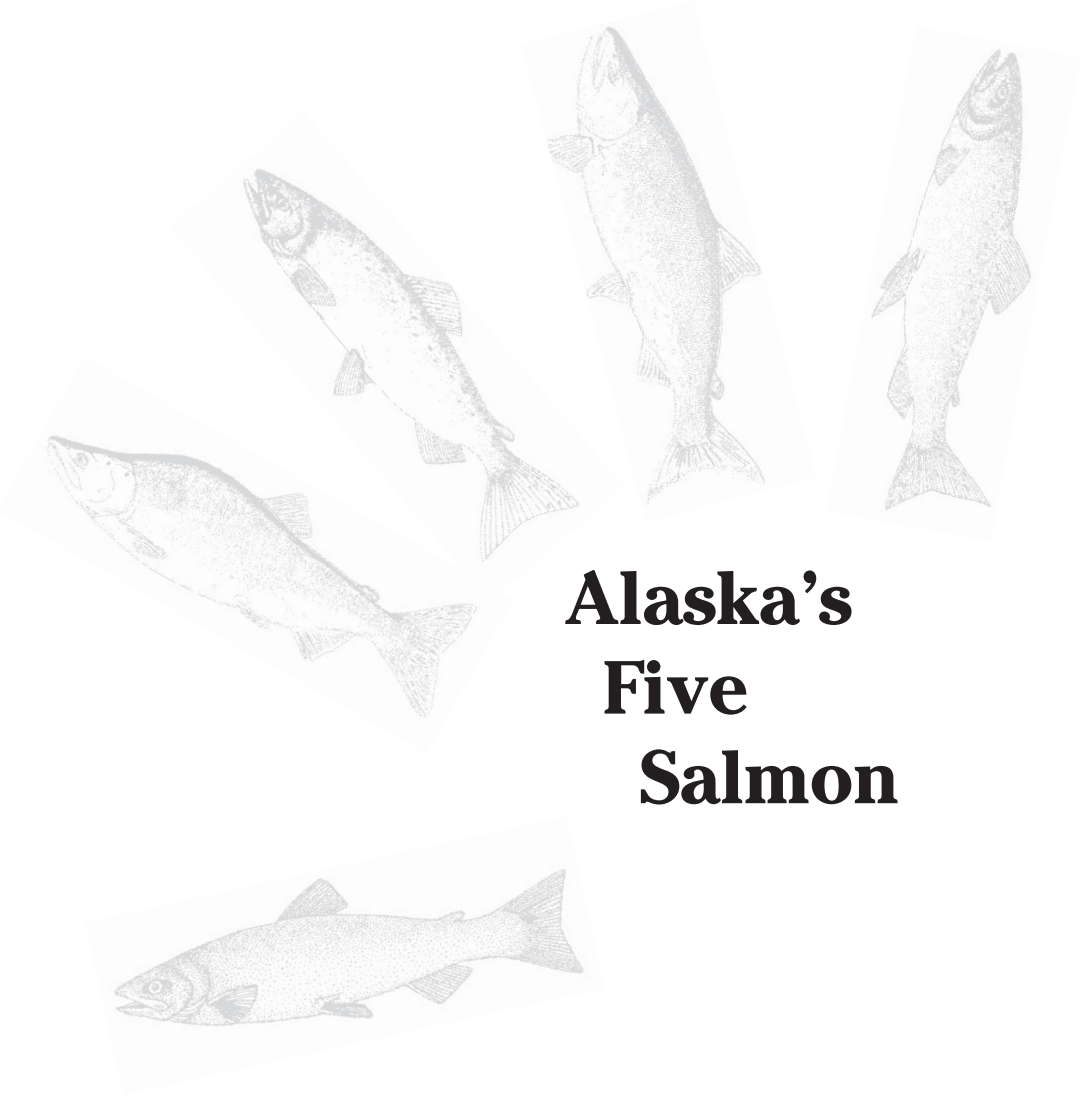

figures spread out and thumb toward the bottom of the page.

Have a partner trace the outline of your right hand,

Alaska's Five Salmon

Genus: _____ means _____ .

TECHNICAL DRAWING

KING salmon =

_____

SILVER salmon =

_____

RED salmon =

_____

Five Species of Salmon

PINK salmon =

_____

CHUM salmon =

_____

www.adfg.state.ak.us
or Alaska's Wild Salmon, pp 11-12

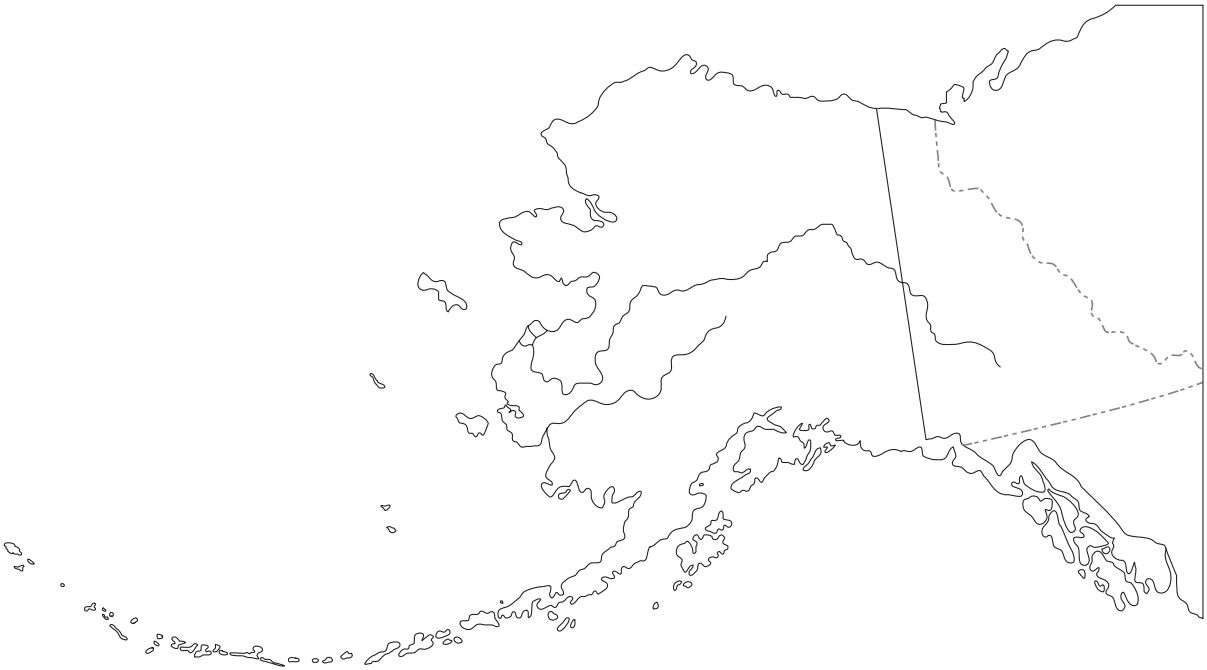

Where are you? _____, Alaska.
Put a small X on that spot on the map.
(city)

What major watershed do you live in? _____

_____ . Please trace the major river in your watershed in blue.

On the following page, please draw a picture of the watershed that your salmon originate. Be sure to include the source, major tributaries, major land features (mountains, lakes, etc.), and the mouth.

Looking ahead at salmon studies

	What do you know about…	What would you like to know about…
The salmon life cycle?		
Salmon needs and threats?		
The water cycle?		
Healthy salmon habitat?		
Salmon anatomy?		
Incubation?		

Egg Take

Date: _____

Location: _____ **Time:** _____

What is an “egg take?” Make a prediction.

_____

Draw and describe:

Egg Take Scavenger Hunt

Date:_____ Where:_____ Time:_____ SALMON CARCASS	Date:_____ Where:_____ Time:_____ SOMETHING MANMADE	Date:_____ Where:_____ Time:_____ SALMON PREDATOR
Date:_____ Where:_____ Time:_____ SOMETHING that POLLUTES	Date:_____ Where:_____ Time:_____ SILVER SALMON	Date:_____ Where:_____ Time:_____ HABITAT DAMAGE
Date:_____ Where:_____ Time:_____ SCIENTIFIC TOOL	Date:_____ Where:_____ Time:_____ INDICATOR of WEATHER	Date:_____ Where:_____ Time:_____ SALMON REDD

Habitat drawing and details

Describe your human habitat. What do you need for survival?

Describe your salmon habitat. What do they need for survival?

DRAW your salmon's watershed!

Salmon life cycle

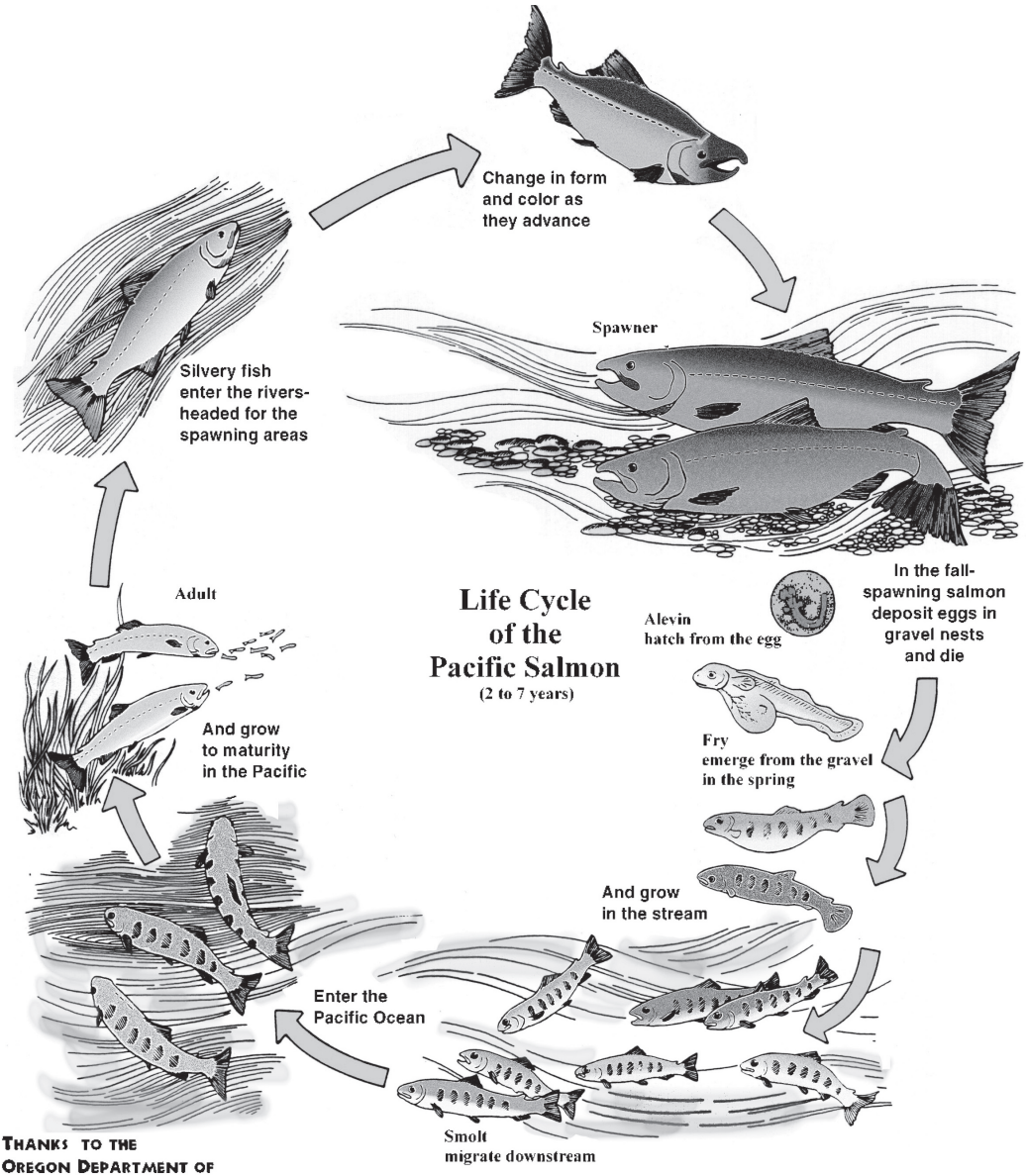

Length of life cycle varies with species and conditions

Thanks to the Oregon Department of Fish and Wildlife "Stream Scene" Curriculum

Salmon life cycle

Life cycle stage	Needs		Threats	
	Habitat	Food	Predators	Other
Egg				
Alevin				
Fry				
Smolt				
Adult Salmon				
Spawner				

Salmon external anatomy

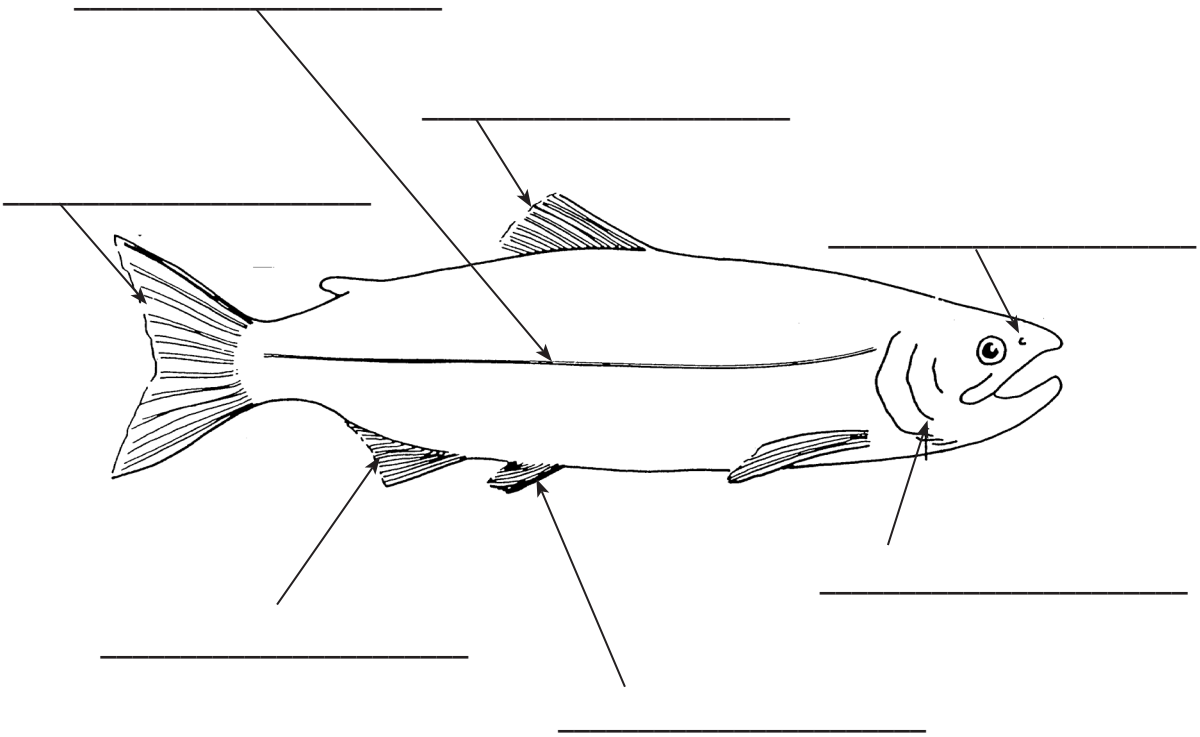

Label with name and function of each stucture.

Salmon internal anatomy

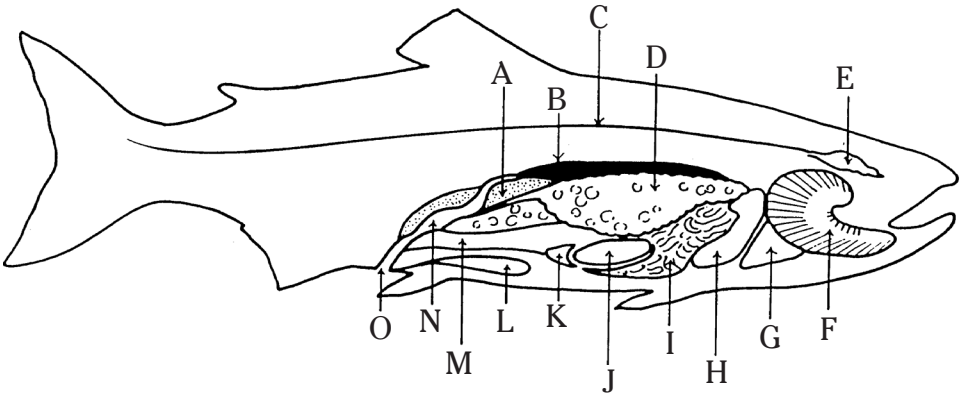

Label with name of structure

A _____

B _____

C _____

D _____

E _____

F _____

G _____

H _____

I _____

J _____

K _____

L _____

M _____

N _____

O _____

The Foo

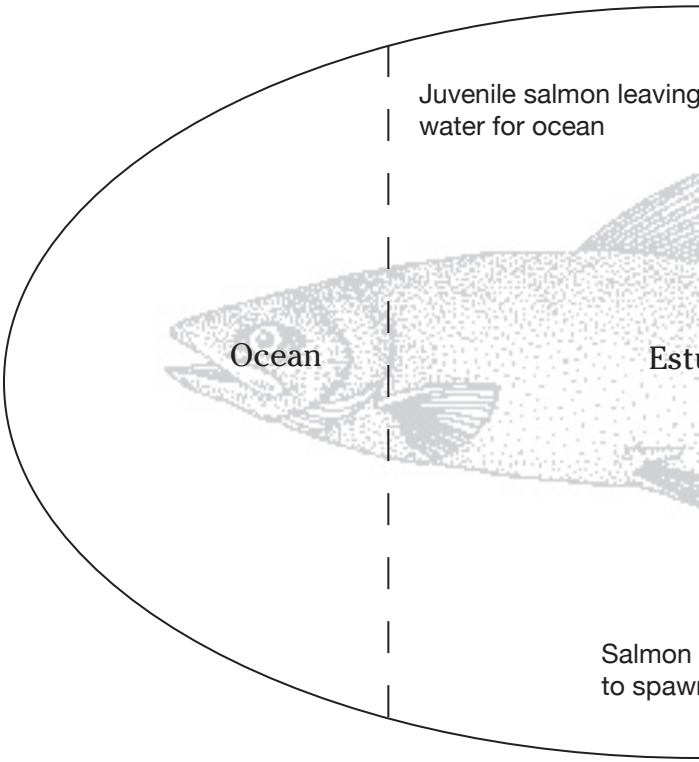

Draw in the plants and animals in the food web of one of the salmon's major habitats (ocean, estuary, freshwater). Be sure to show who eats whom.

How would removing one organism in your habitat affect your food web?

od Web

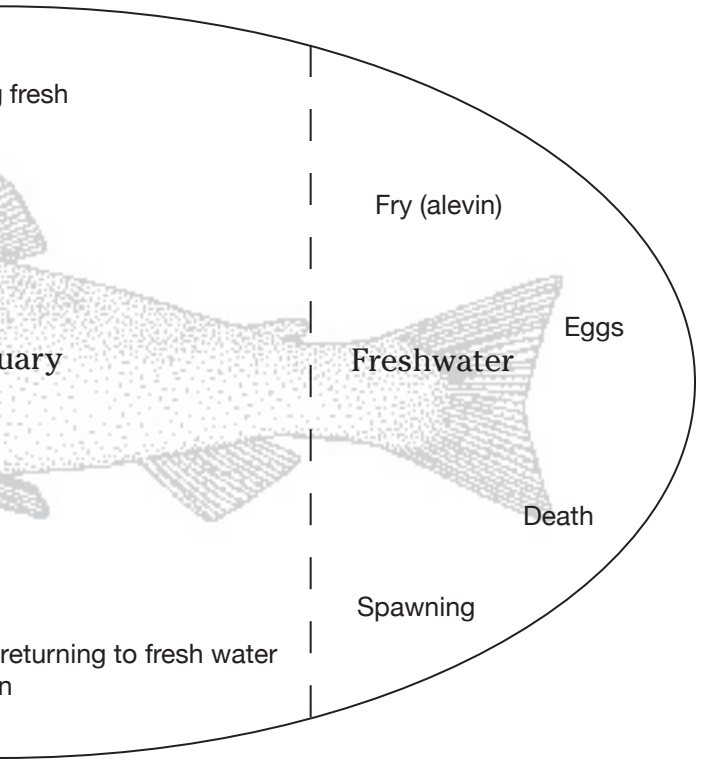

As human beings, how do we impact the food web (other than pollution)?

1. Freshwater _____

2. Estuary _____

3. Ocean_____

Salmon needs and threats

What stage is the most dangerous in a salmon's life?
Support your answer with three facts that you've learned.

Most dangerous _____

1. _____

_____

2. _____

_____

3. _____

_____

LIST four predators

1. _____

2. _____

3. _____

4. _____

What is the most dangerous stage in a human's life?
Support your answer with three facts.

Most dangerous _____

1. _____

2. _____

3. _____

Energy use

Choose two stages of the salmon life cycle.

Stage_____
Gets ENERGY from

Uses ENERGY to

Stage_____
Gets ENERGY from

Uses ENERGY to

Compare & contrast organ

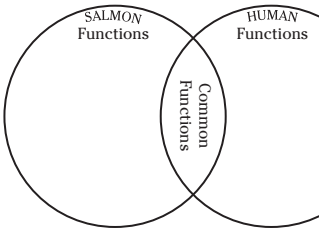

Respiratory system

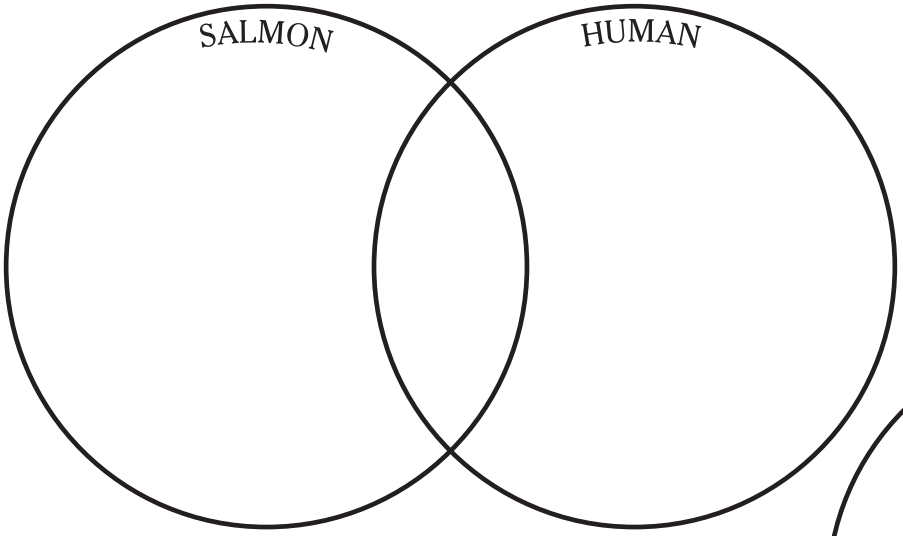

Reproduct

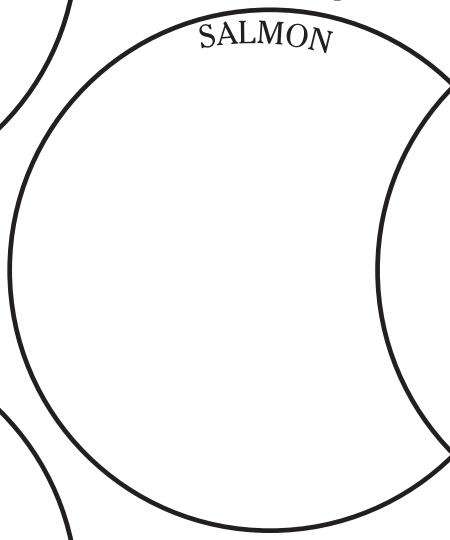

Circulatory system

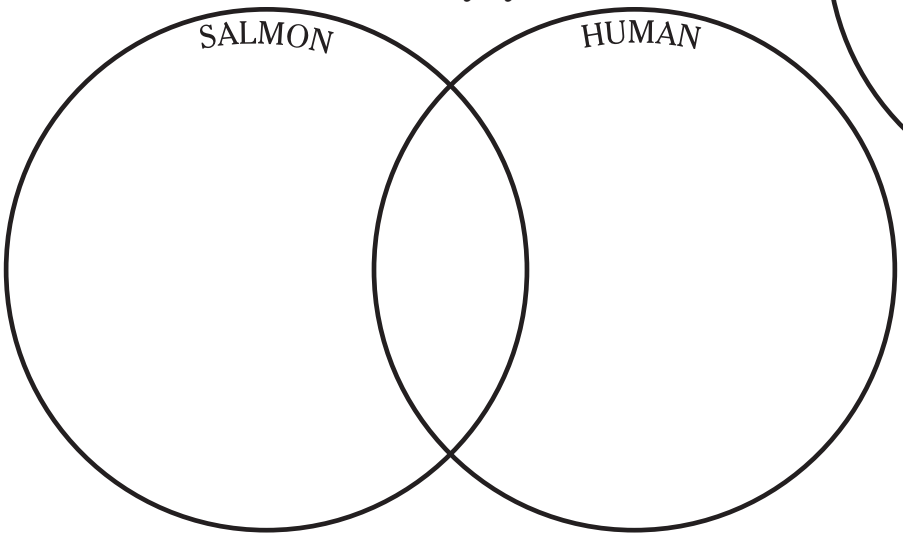

function of salmon vs. human

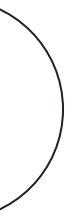

Skeletal system

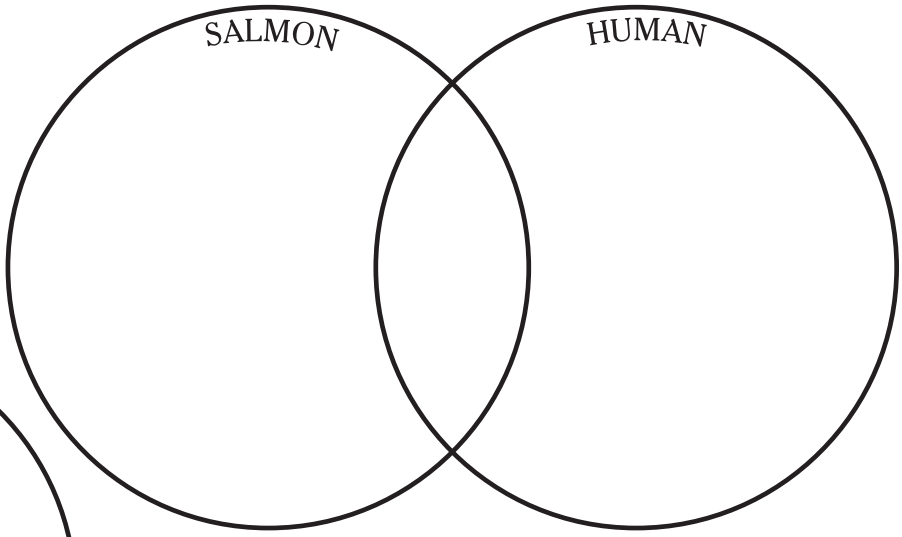

ive system

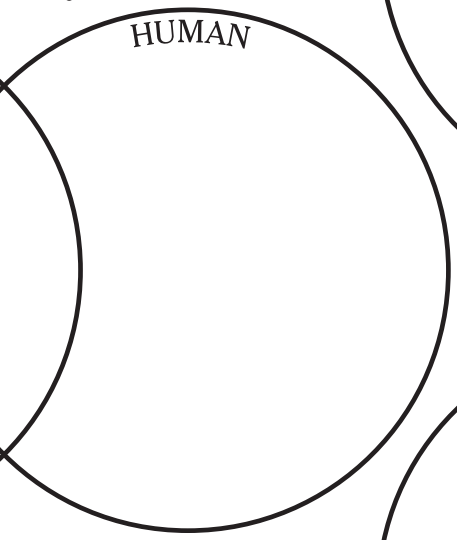

Digestive system

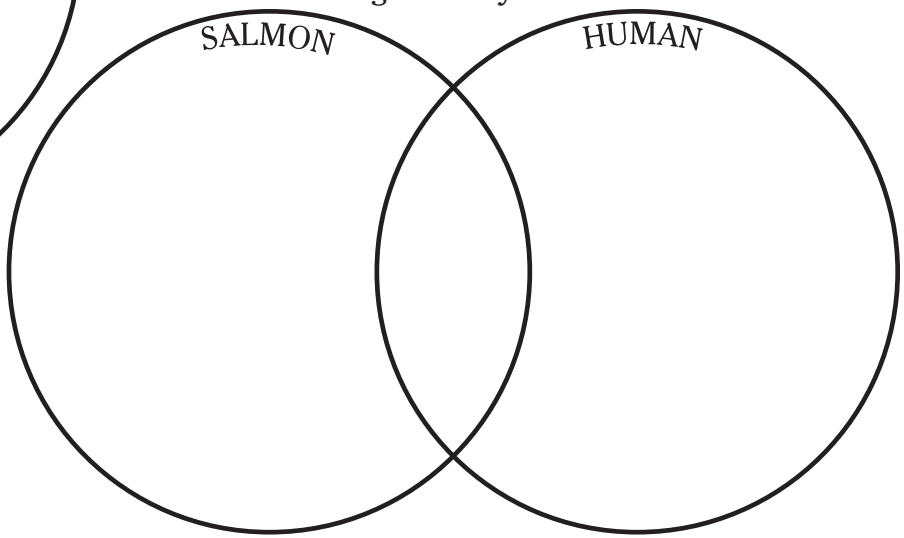

Egg survival

in the classroom tank

	Date	Total	Loss	Variable
Eggs				
Alevin				
Fry				

Fishing Frenzy

…or…how do ***you*** catch salmon?

Where do you live?

Commercial or personal use?

Method of fishing?

What do you know about sustainable harvesting of a resource?

Fish Processing

How do ***you*** prepare/preserve salmon?

Salmon Match Game

Write the word from the column on the left in front of the correct meaning.

Humpy	_____	1. A young salmon ready to go to sea.
Chum	_____	2. A round hole in a gravel bed where salmon eggs are laid.
Fry	_____	3. To lay and fertilize eggs.
Alevin	_____	4. Any fish that is hatched in fresh water but lives most of its life in salt water.
Spawn	_____	5. Very tiny plants and animals that live in the sea.
Chinook	_____	6. Salmon young that have used up their yolk sac.
Redd	_____	7. Newly hatched salmon with its yolk sac still attached to its body.
Sockeye	_____	8. A kind of circle of life. The chain of life from birth to death, to birth again.
Life cycle	_____	9. The symbol of male animals.
♀	_____	10. The symbol for female animals.
Plankton	_____	11. Another name for a smolt.
Fingerling	_____	12. Red salmon
Anadromous	_____	13. King salmon
Coho	_____	14. Dog salmon
Smolt	_____	15. Silver salmon
♂	_____	16. Pink salmon

16 right: Biologist 13-15 right: Better luck next time 10-12 right: Just getting started Under 10 right: Well, I like to eat fish!

3–2–1 SPAWN

3 things I learned	2 things to tell my mom	1 question to ask Fish & Game

Only the strong survive

(adapted from the Alaska State Museum's Salmon Kit)

Use the numbers below to find out how many salmon are left.
Use this page for your work.

1. A salmon deposited 5,000 eggs in a redd. _____
2. Five-hundred (500) eggs were not fertilized. _____
3. Sixty (60) were washed out of the gravel when a 3-wheeler crossed the stream. _____ _____
4. Mud from building a new subdivision eroded into the stream and suffocated one-thousand (1,000). _____
5. Three-hundred (300) alevins died because they were very weak. _____
6. After the alevins developed into fry, five-hundred (500) were eaten by other fish in the stream. _____
7. Forty-one (41) were eaten by birds. _____
8. As they neared the ocean, 260 salmon were caught in a pool where they got too hot because of thermal pollution from a coal-fired power plant. _____
9. In the ocean 1,500 were eaten by bigger fish. _____
10. Seals ate 95. _____
11. Fishermen caught 556. _____
12. As the salmon returned to their spawning stream, bears ate 180 of them. _____
13. Three (3) were dashed against the rocks trying to jump a waterfall. _____
14. The rest of the salmon spawned. _____
15. HOW MANY SALMON WERE LEFT TO SPAWN? _____

Your favorite salmon recipe

Word search

Can you find the 13 “salmon words” in the squre below? Some words may be diagonal or even backwards!

R	E	U	S	A	M	O	N	P	V	I	Q	U	Y
M	O	Z	R	M	N	U	Y	L	B	D	D	E	R
X	N	C	G	A	P	A	K	S	O	C	I	M	F
S	O	C	K	E	Y	E	D	S	P	A	U	N	T
L	M	A	I	R	O	D	N	R	N	A	S	B	O
N	L	R	O	T	I	G	N	Y	O	V	V	S	T
I	A	H	B	S	P	A	W	N	M	M	I	G	K
V	S	I	C	L	D	E	M	E	U	N	O	T	S
E	G	H	S	C	T	A	R	S	H	O	N	U	T
L	N	S	I	A	P	E	N	U	C	T	P	A	S
A	I	G	R	N	O	B	B	L	E	O	P	S	I
Q	K	G	U	N	S	V	E	S	T	E	H	R	D
S	I	E	S	P	I	N	K	S	A	L	M	O	N
M	S	U	H	C	N	Y	H	R	O	C	N	O	Y

1. ALEVIN
2. ANADROMOUS
3. CHUM
4. COHO
5. EGGS
6. FRY
7. KING SALMON
8. MIGRATE
9. PINK SALMON
10. REDD
11. SOCKEYE
12. SPAWN
13. STREAM

Things I've learned about salmon

©2009
Funded by a grant through Alaska Department of Fish and Game
Jay Baumer
Aquatic Education Fisheries Biologist
Alaska Department of Fish and Game
Division of Sport Fish, Region II

Publication design by Pamela Butcher

ASD Science Teachers:
Judith Onslow
Catherine Boutin
Shannon Bolog
Susan Oliver
Ella Bredthauer
Helen O'Harra

Anchorage School District

Educating All Students for Success in Life